Scrivi il numero QUATTRO

4		4		4		4		4		4
4										
Q	U	A	T	T	R	O				

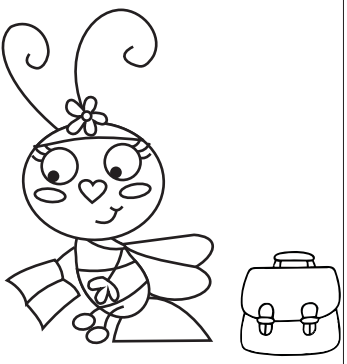

Indica con una X i riquadri che contengono 4 elementi.

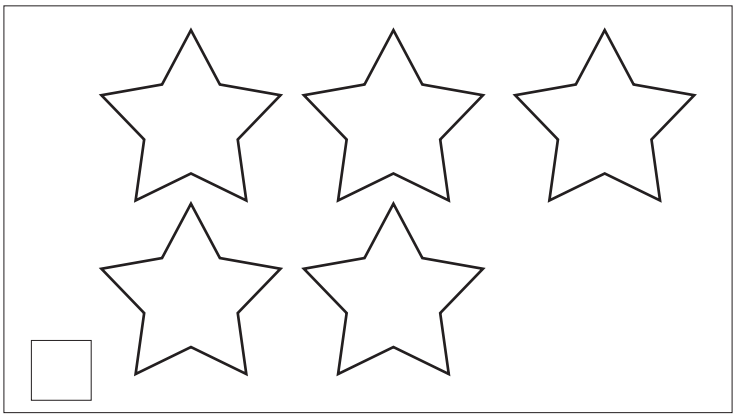

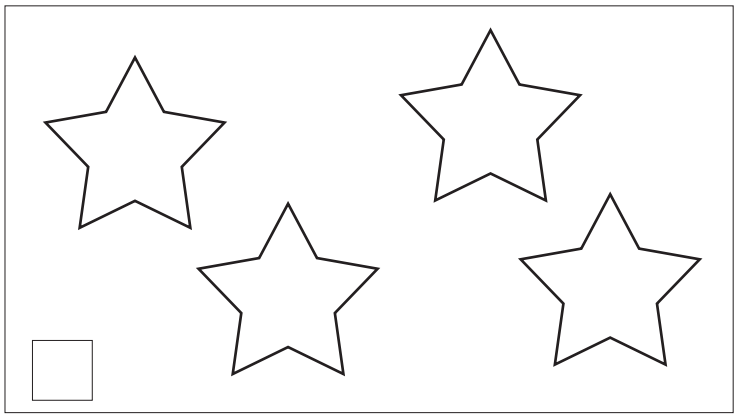

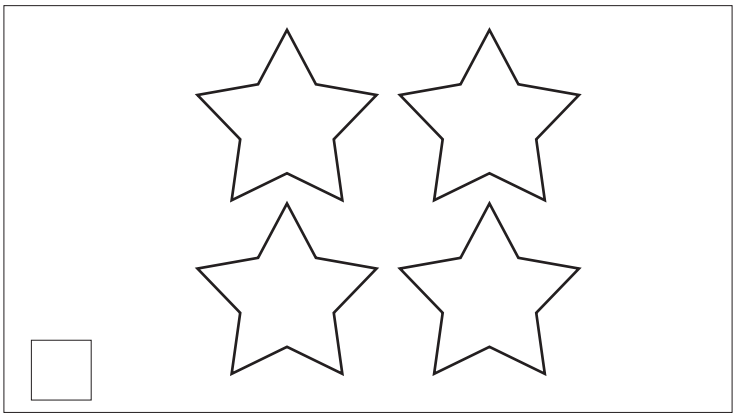

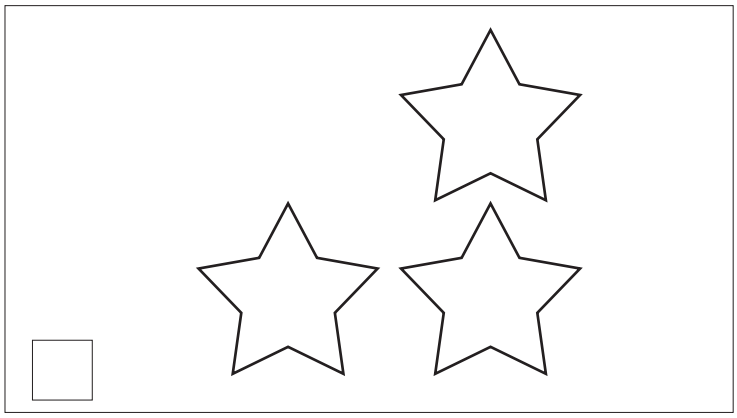

Disegna tu.

Stelle

4

4 4 4 4 4 4 4 4 4

4 4 4 4 4 4 4 4 4

4 4 4 4 4 4 4 4 4

4 4 4 4 4 4 4 4 4

Riconoscere, scrivere e confrontare il numero 4.

www.MaestraMary.altervista.org