Scrivi il numero SEI

6		6		6		6		6		6
6										
S	E	I								

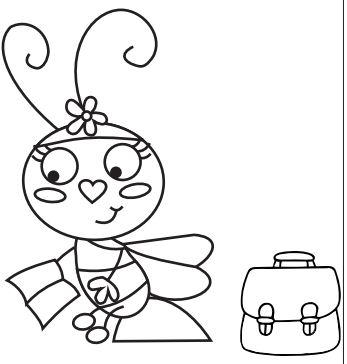

Indica con una X i riquadri che contengono 6 elementi.

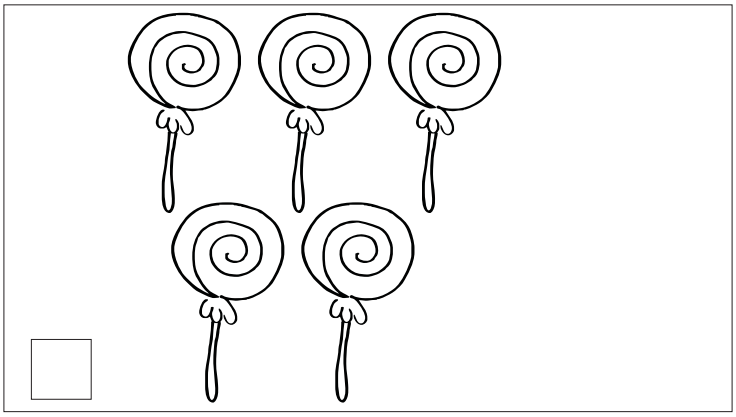

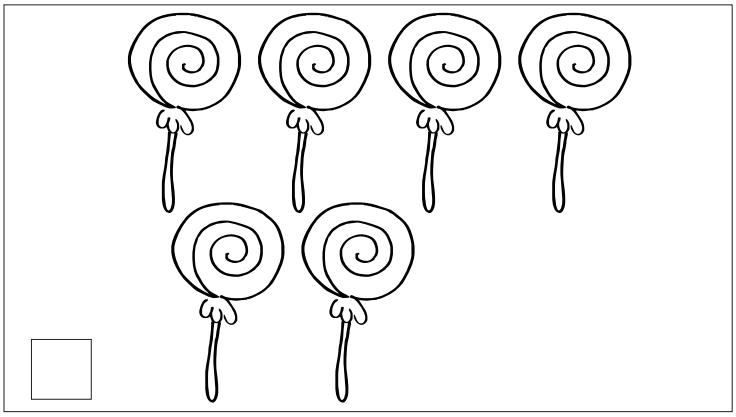

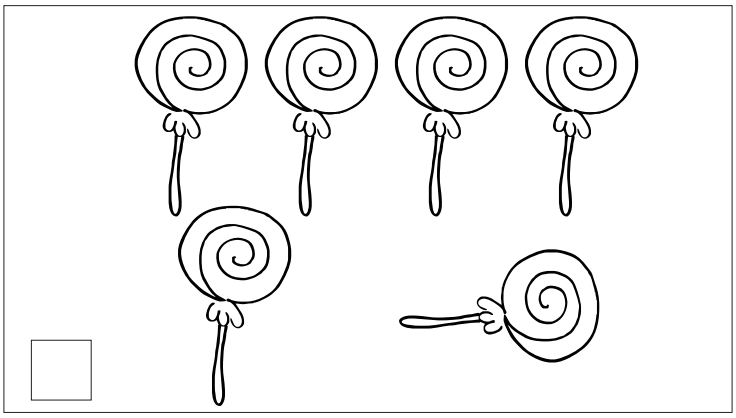

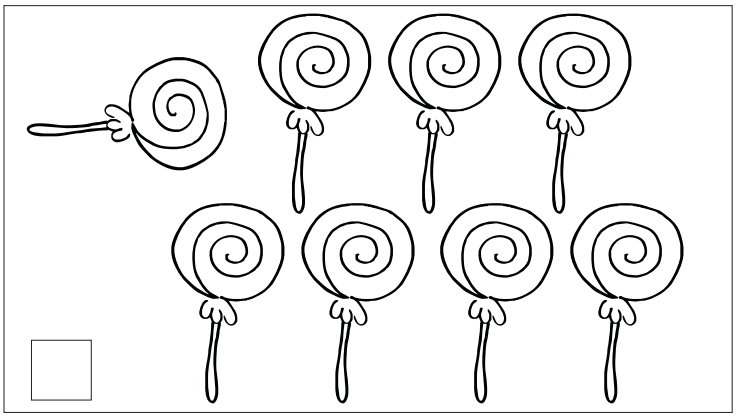

Disegna tu.

6

Lecca-lecca

6 6 6 6 6 6 6 6 6 6

6 6 6 6 6 6 6 6 6 6

6 6 6 6 6 6 6 6 6 6

6 6 6 6 6 6 6 6 6 6

Riconoscere, scrivere e confrontare il numero 6.

www.MaestraMary.altervista.org